Use a tally to count the shapes you see.
Which shape did you see the most?
Which shape did you see the least?

Shape	**Tally**
Cube 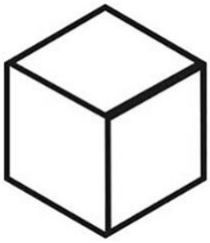	
Cuboid 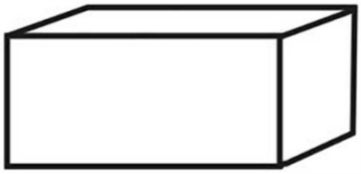	
Cylinder 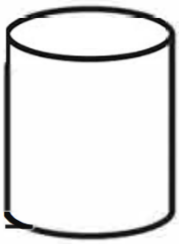	
Sphere 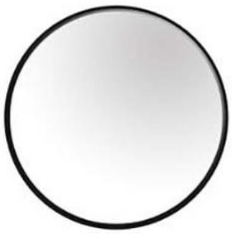	
Cone 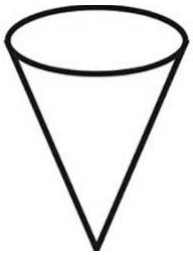	